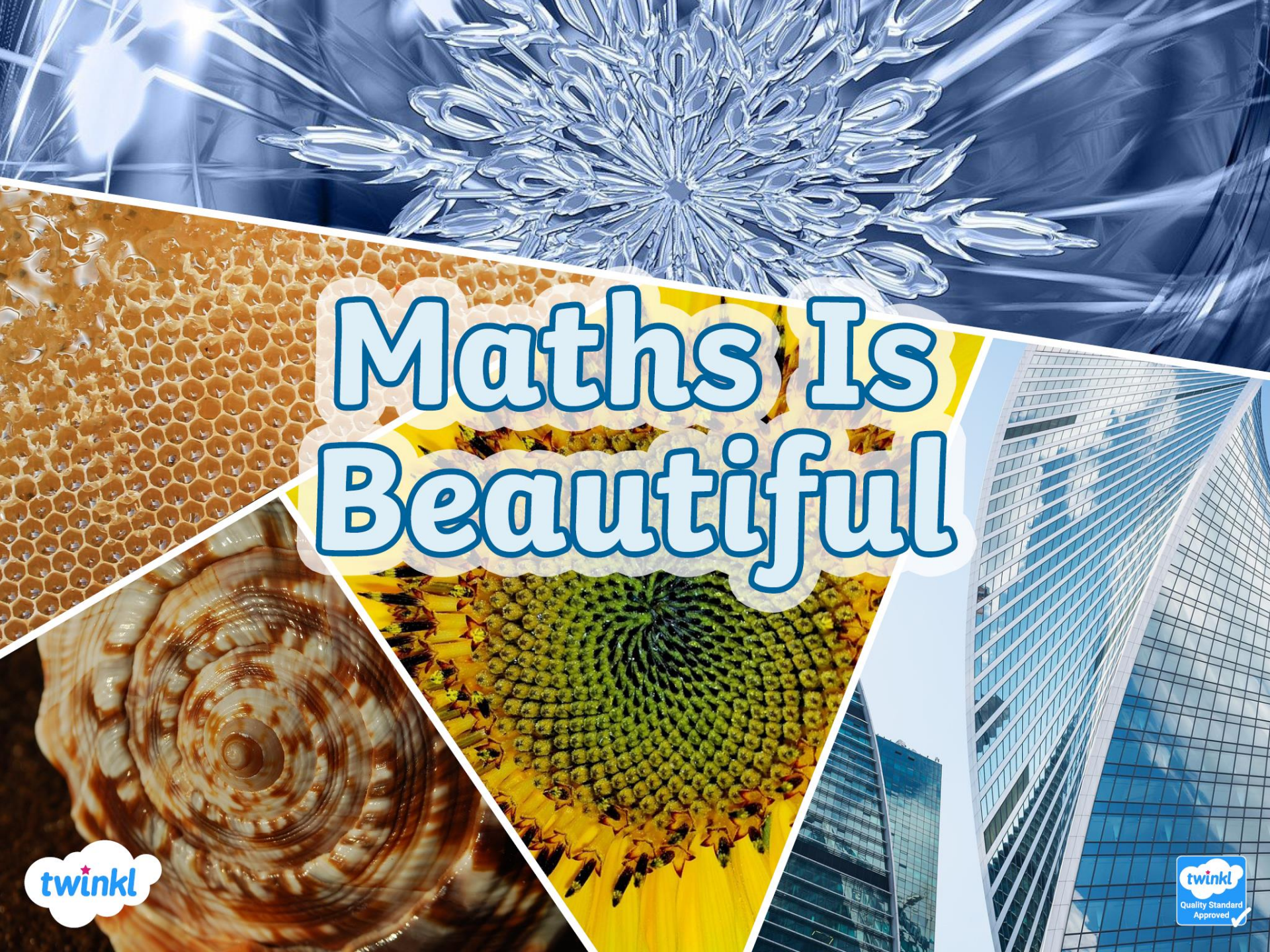
Maths Is Beautiful
twinkl
twinkl
Quality Standard Approved

What shapes can you see here? Can you recognise the same pattern in each picture?

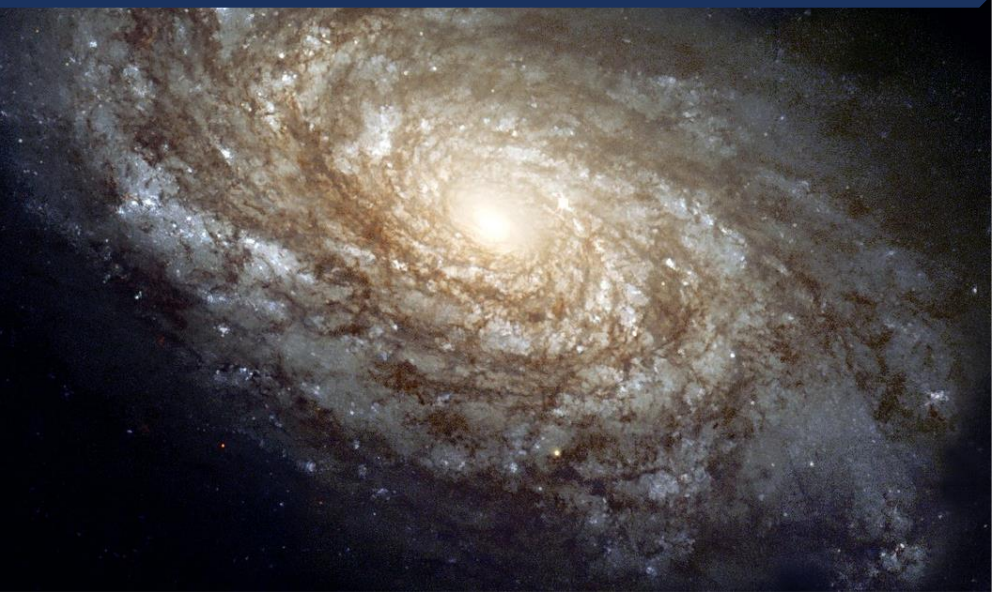

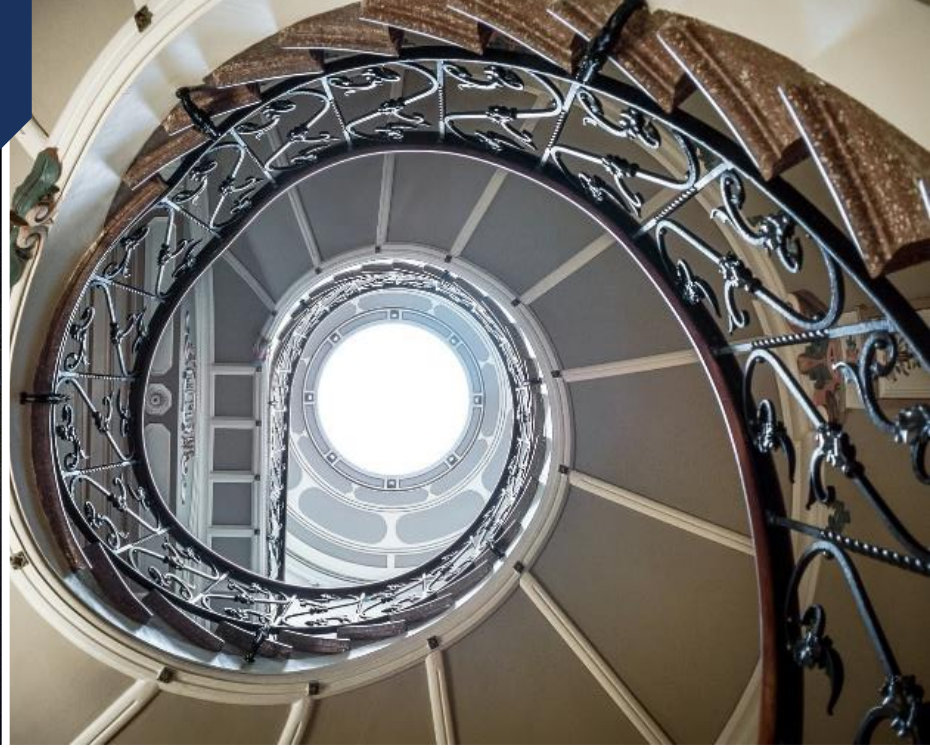

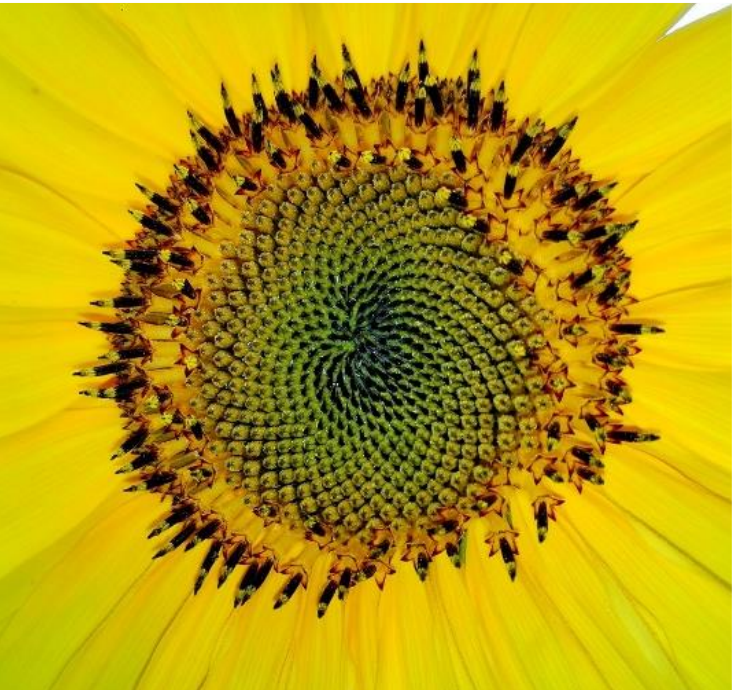

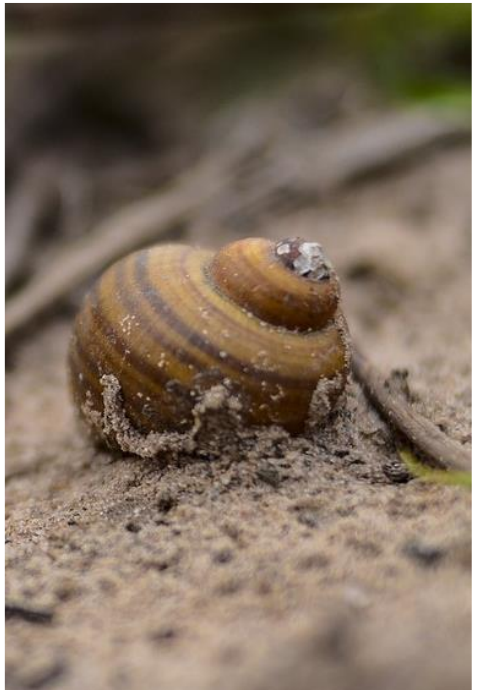

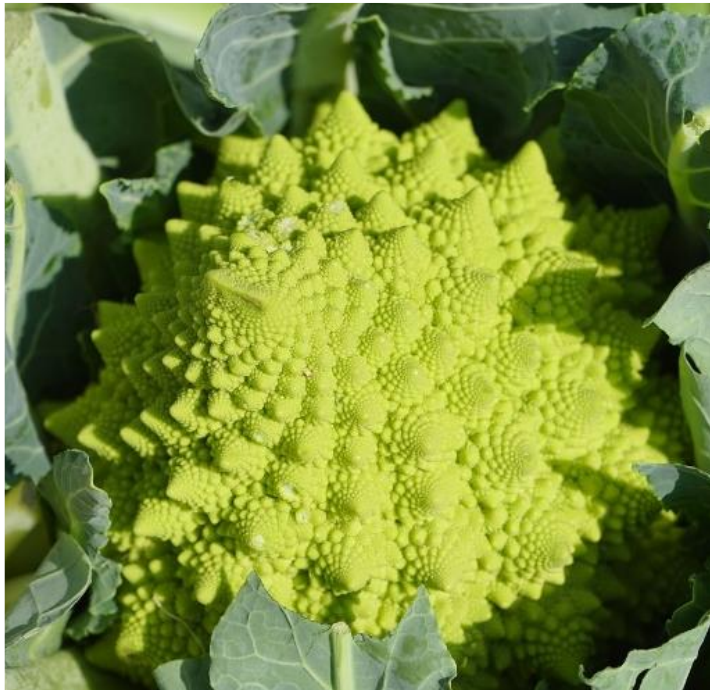

What mathematical feature do the pictures remind you of?

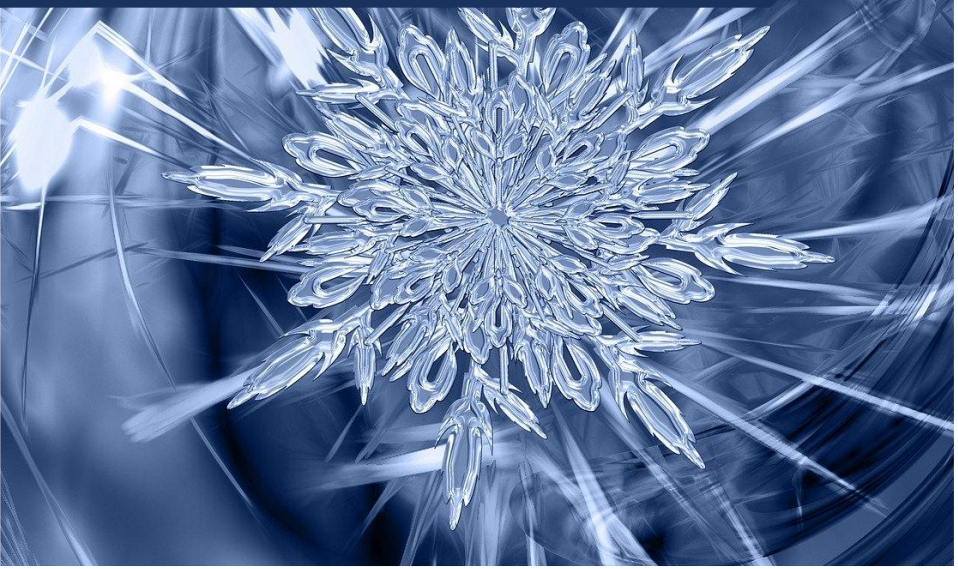

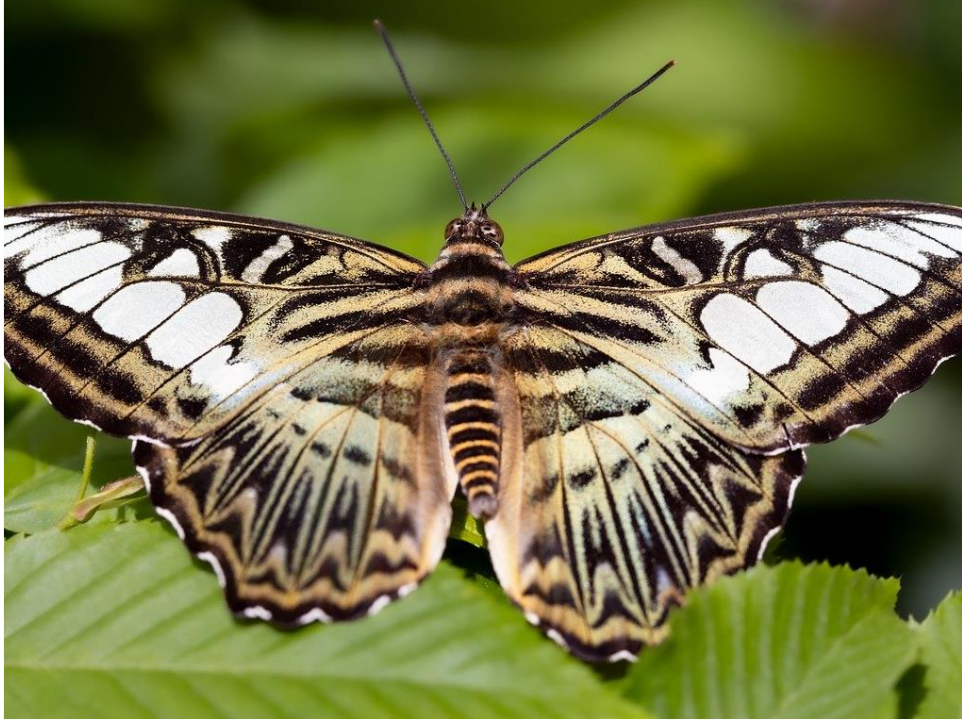

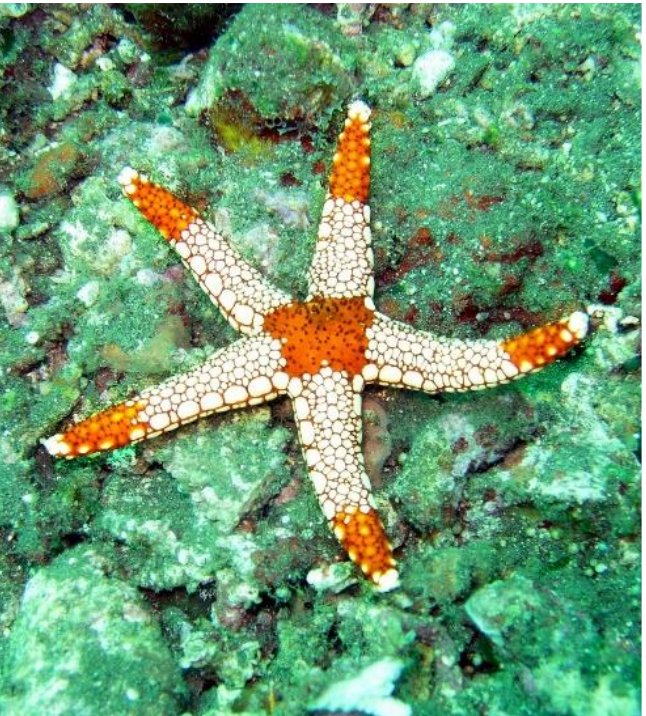

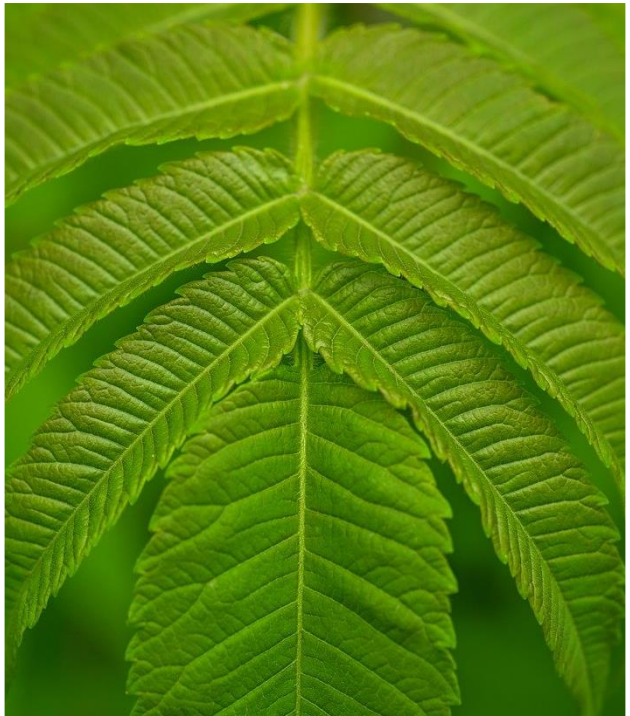

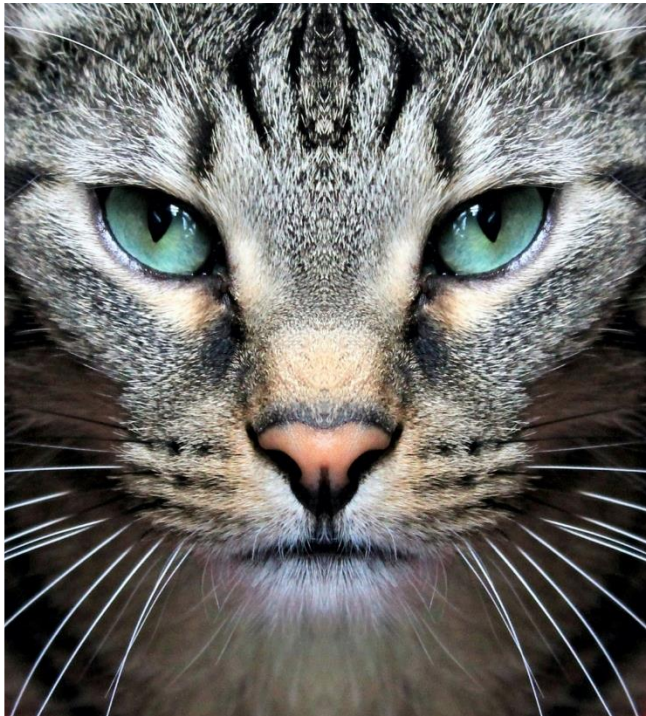

What do you notice here?
How are the patterns similar?

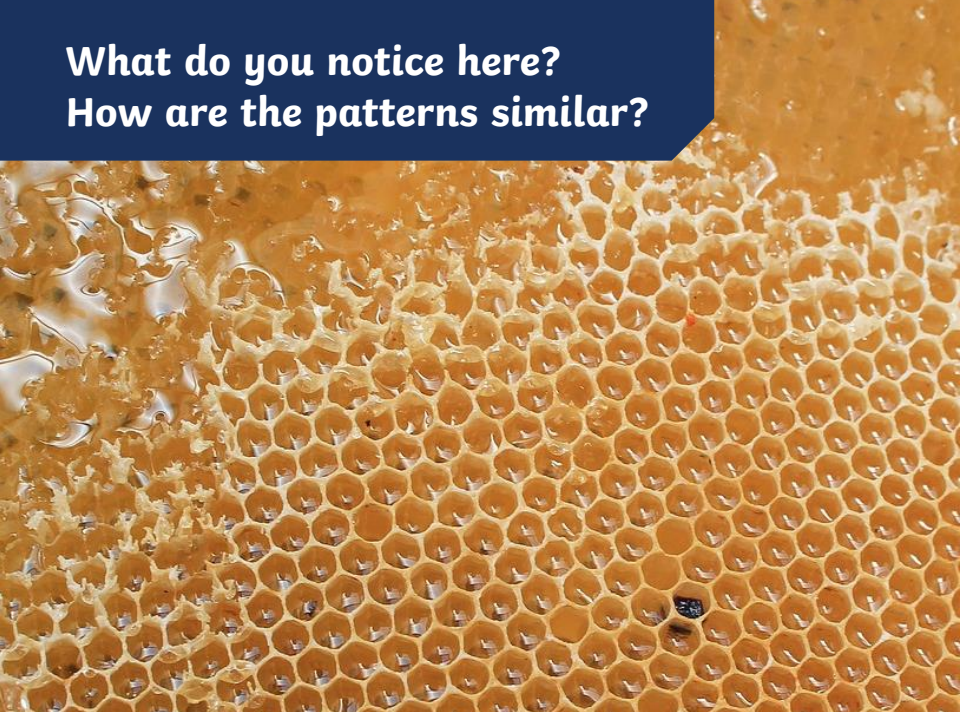

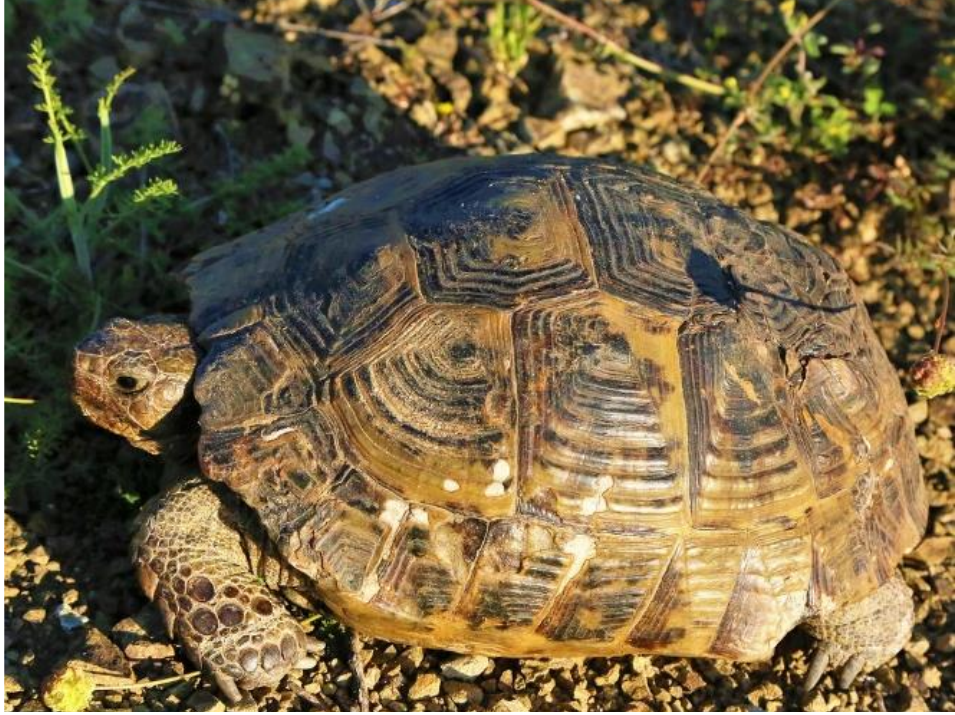

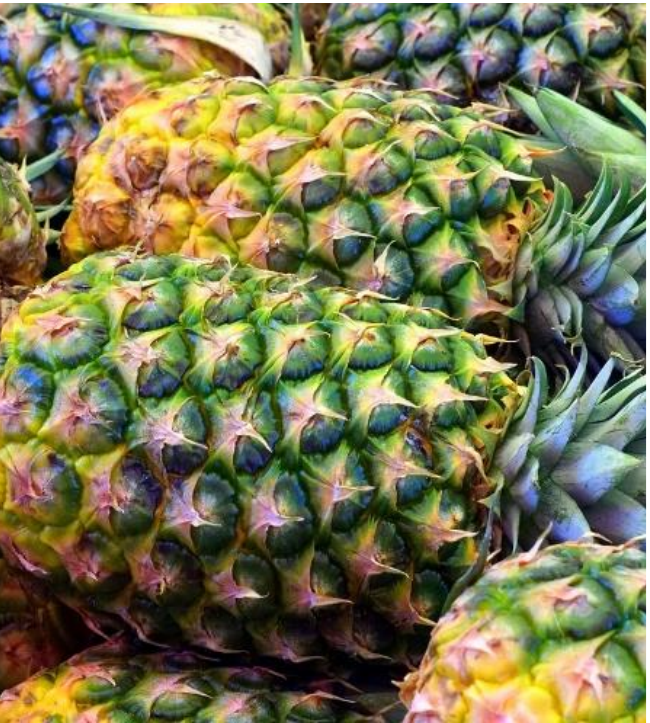

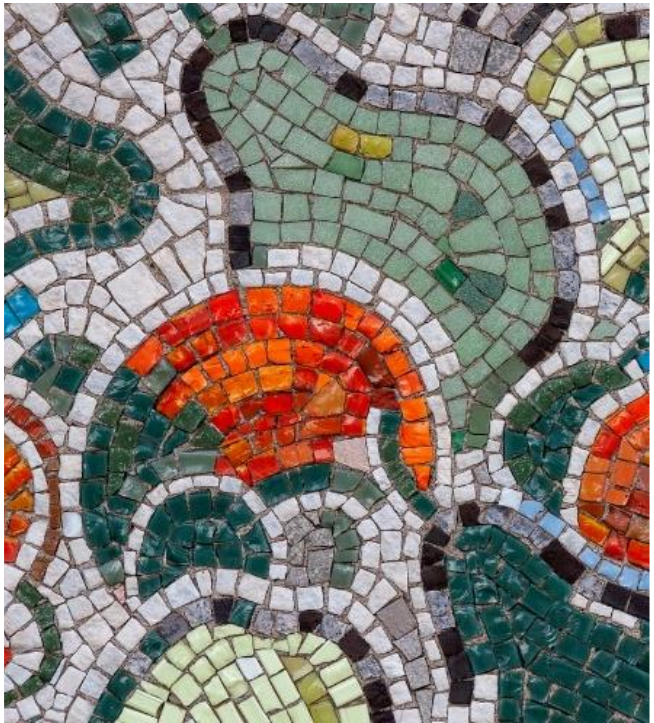

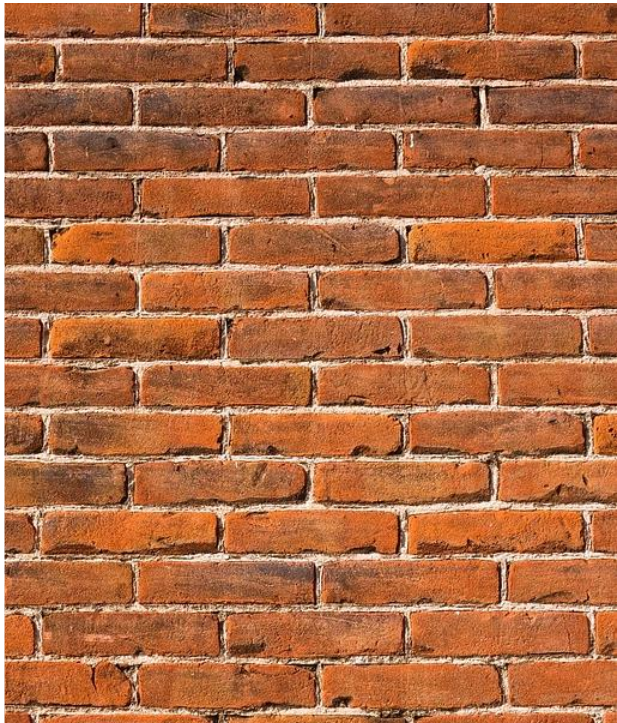

What maths would be involved in creating these structures?

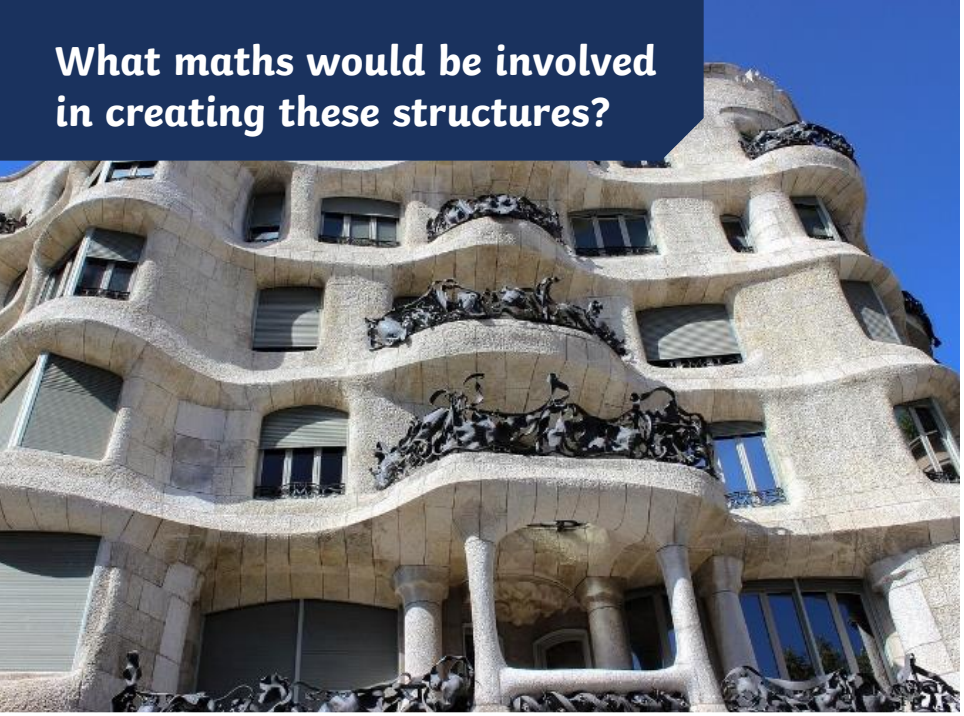

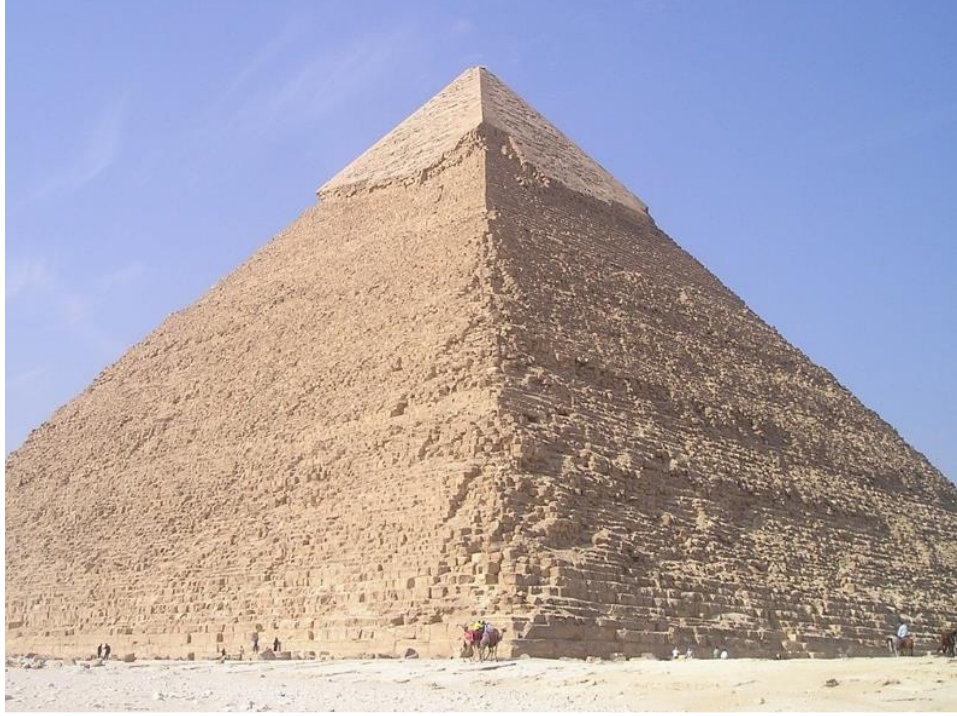

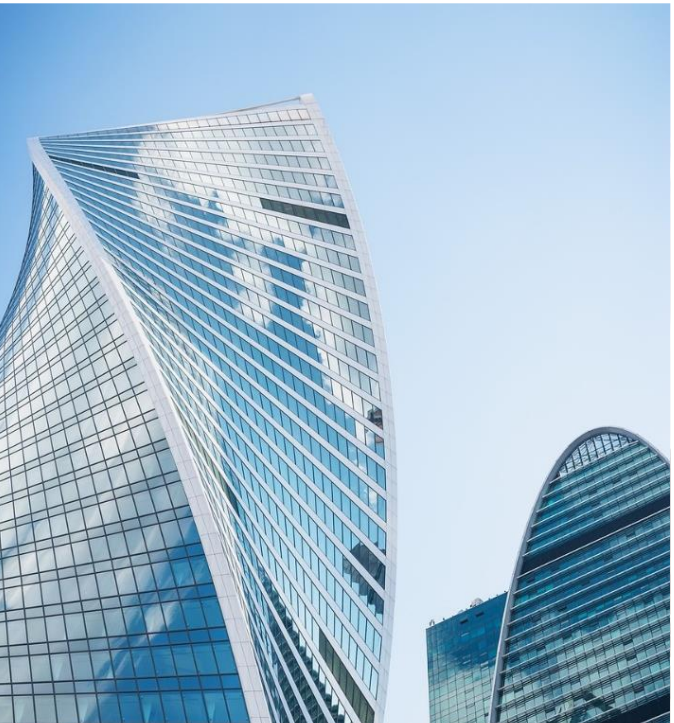

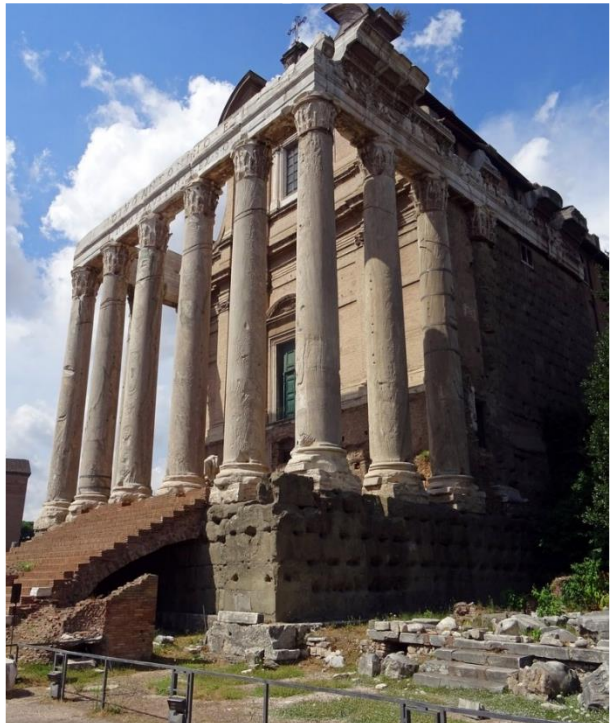

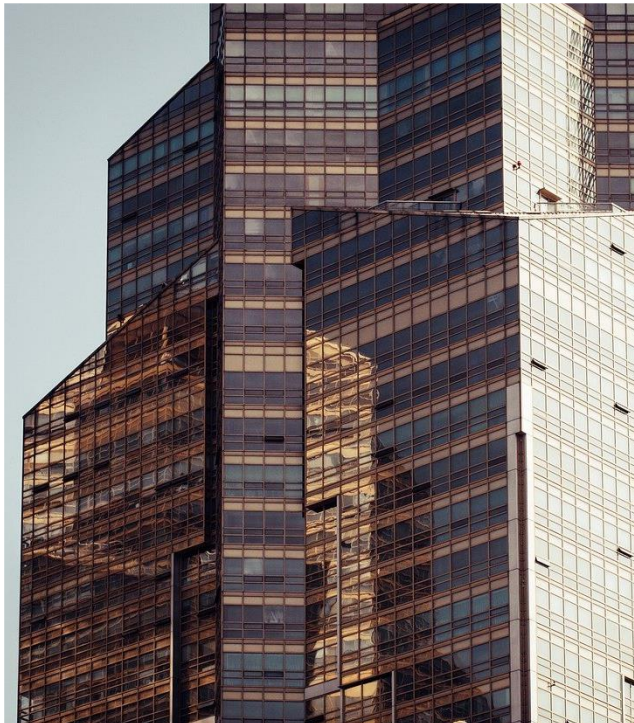

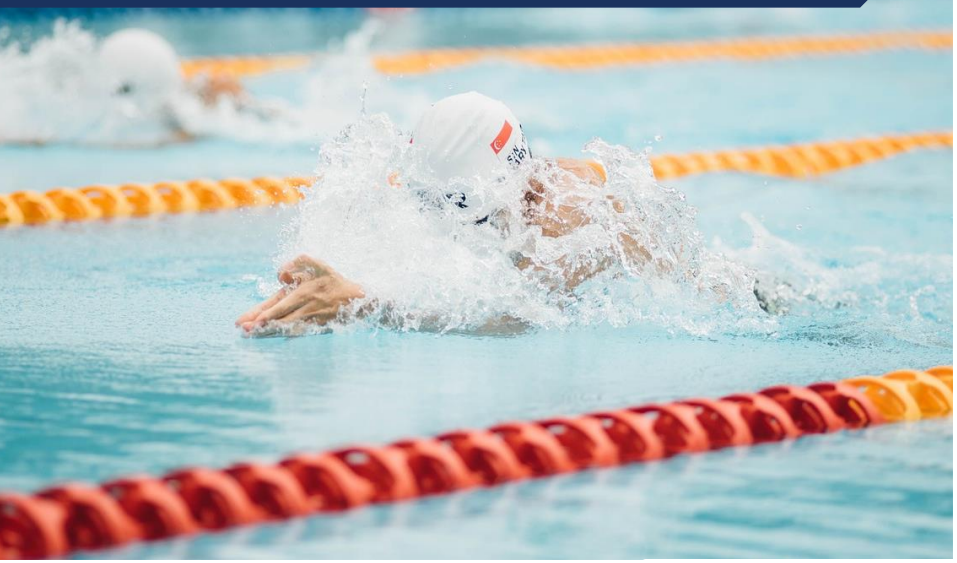

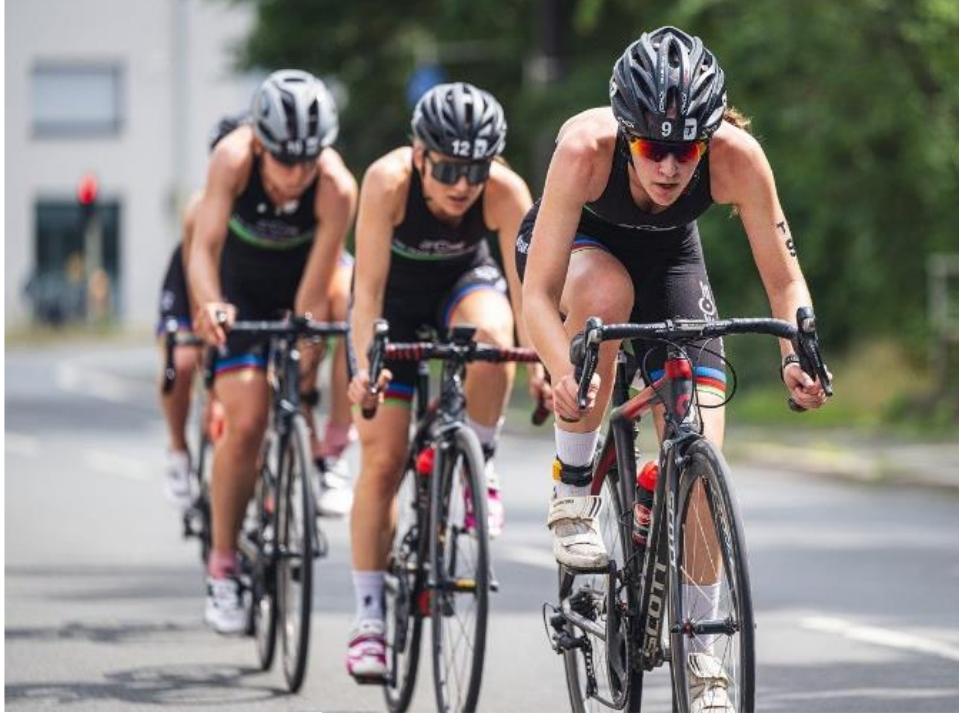

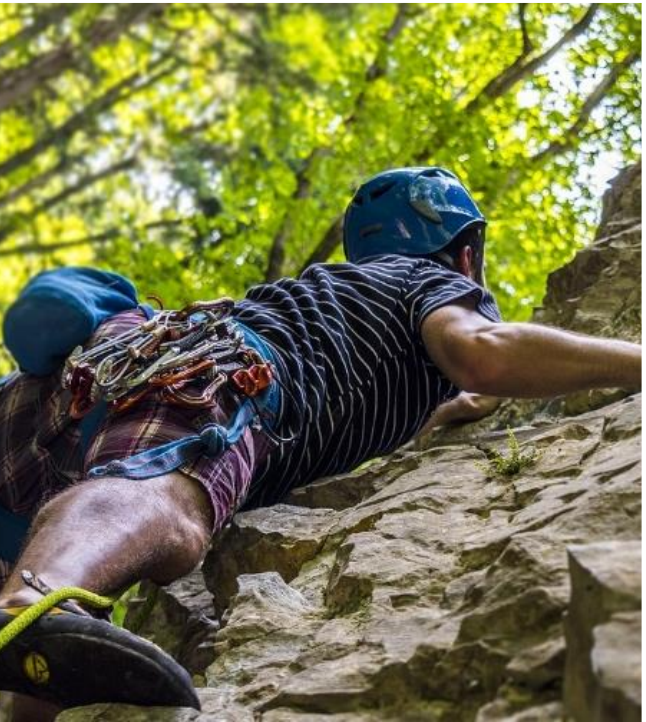

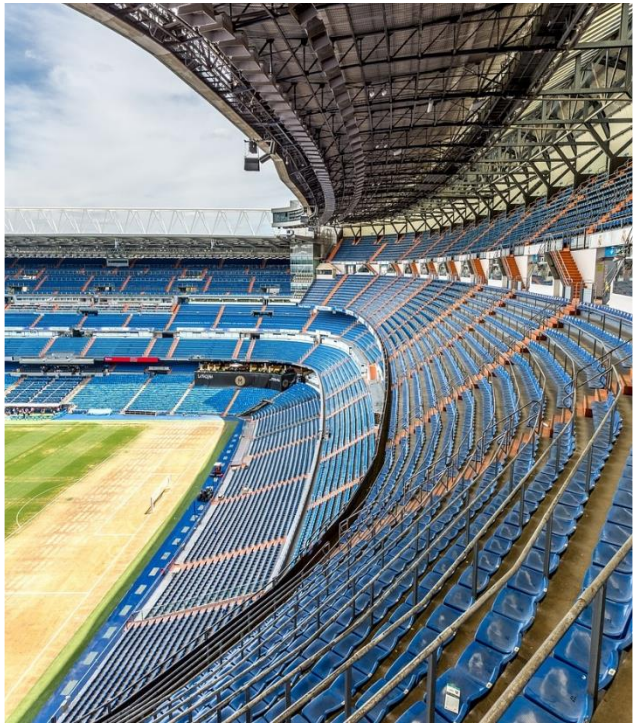

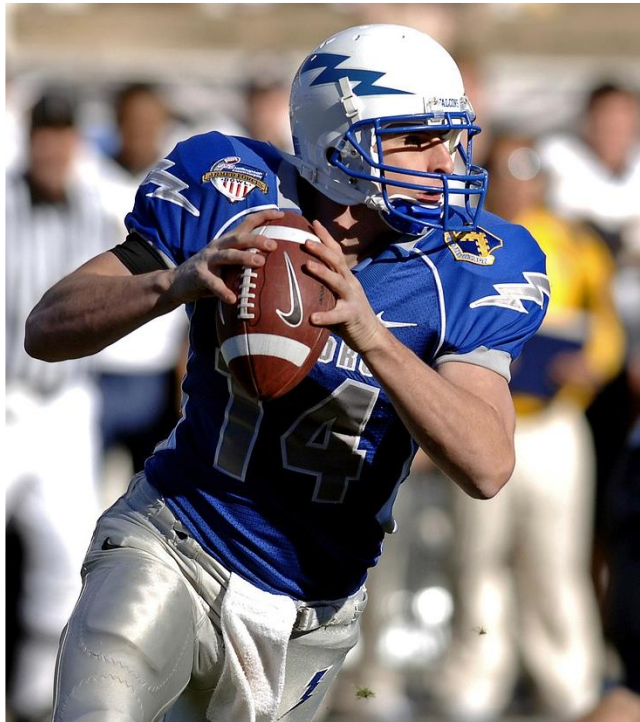

Do you need maths in sport?
How many examples can you think of?

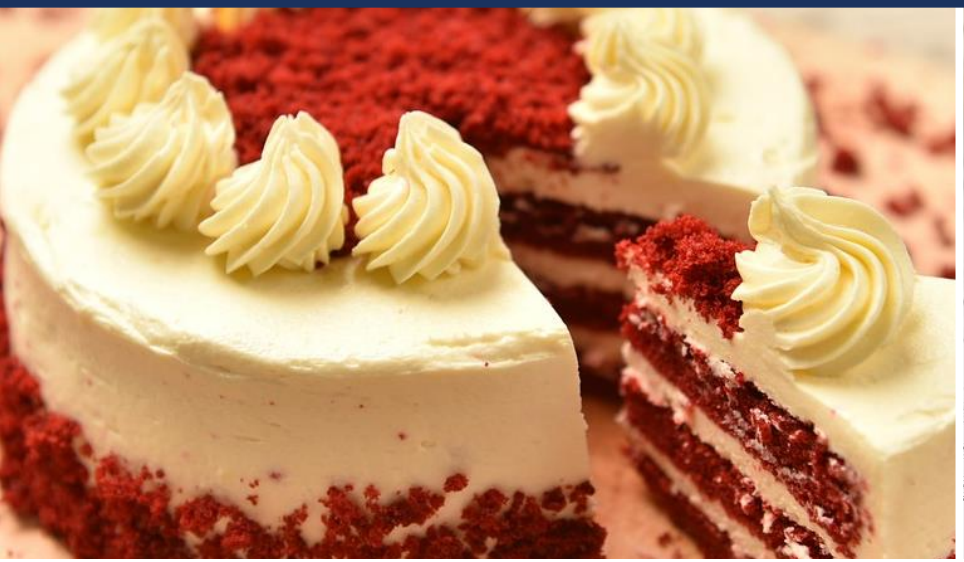

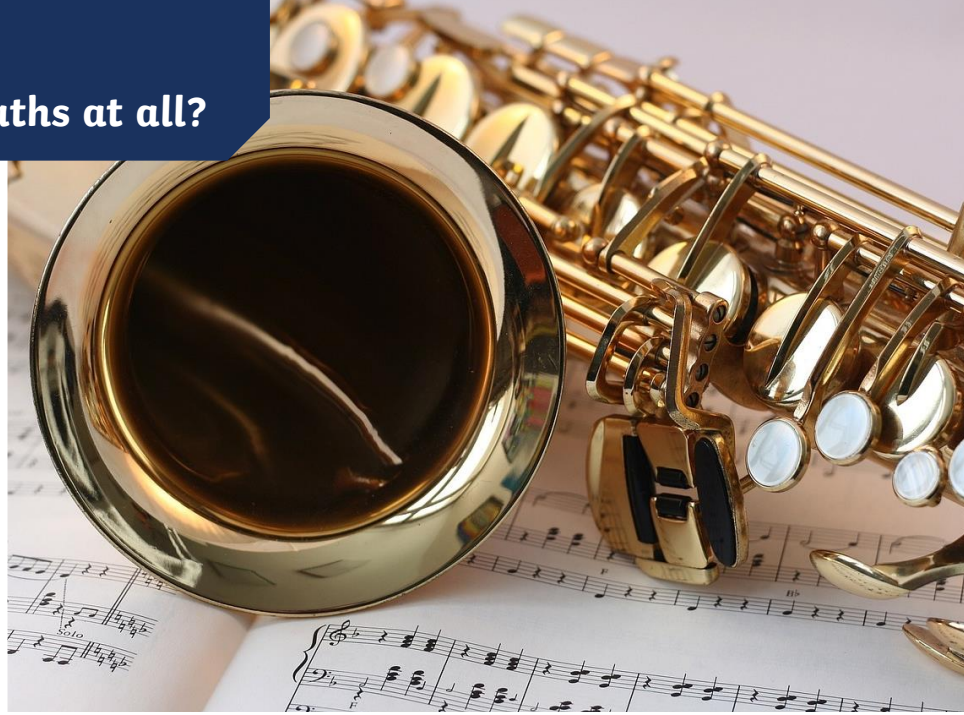

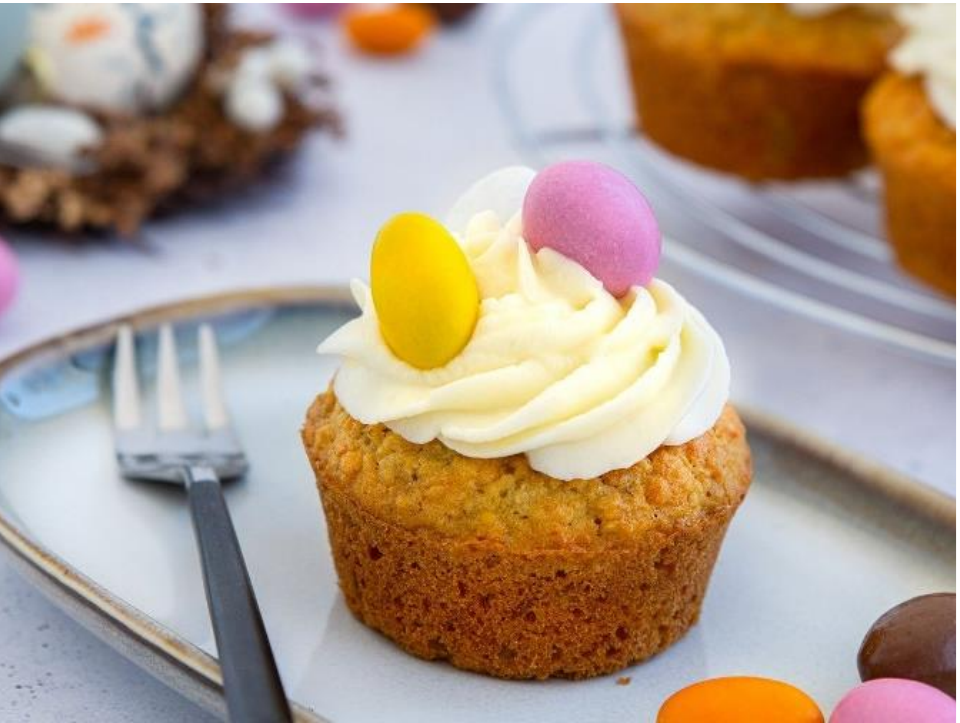

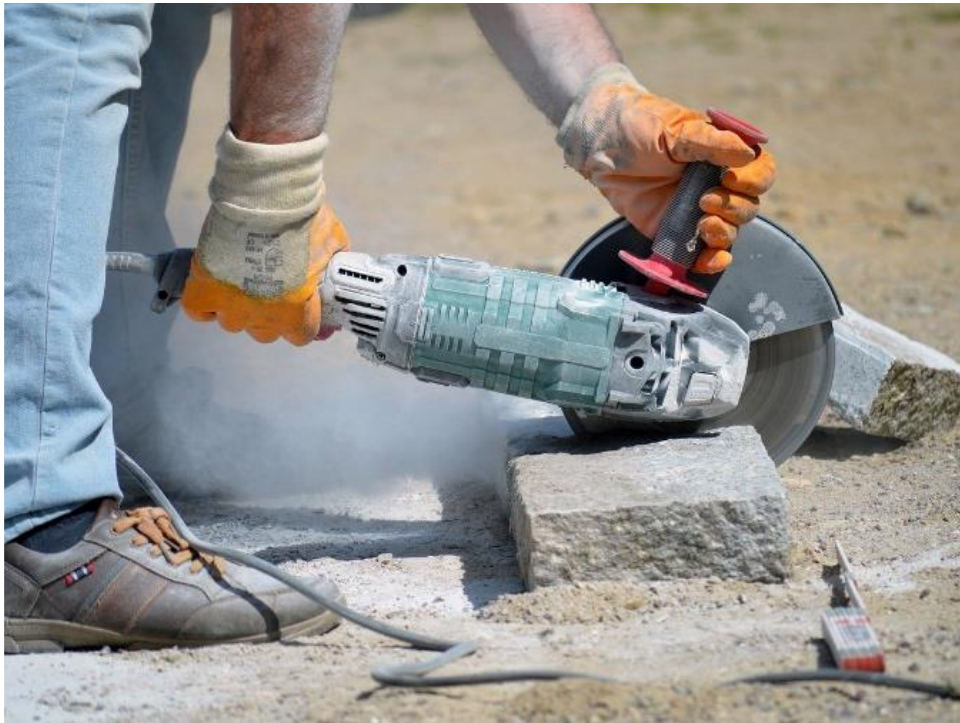

What other areas of life require maths skills?
Are there any areas that don't require any maths at all?

Frank Barnes
School for Deaf Children

World Maths Day
Wednesday 2nd April 2025

Mathletics
WORLD MATHS DAY 2025

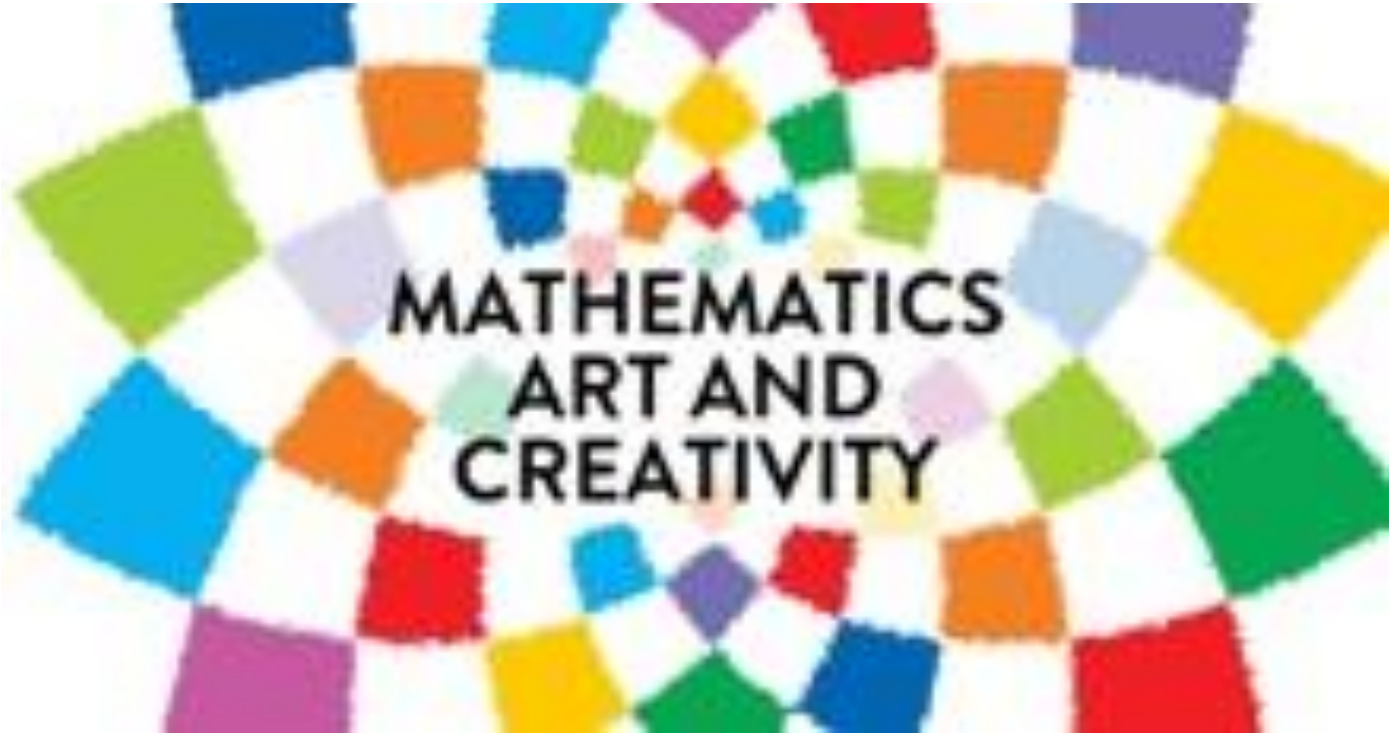

twinkl.com

Maths and Art

Maths and art are more closely linked than you think. Most artists and mathematicians use geometry in their work including shapes, symmetry, proportion, and measurement.

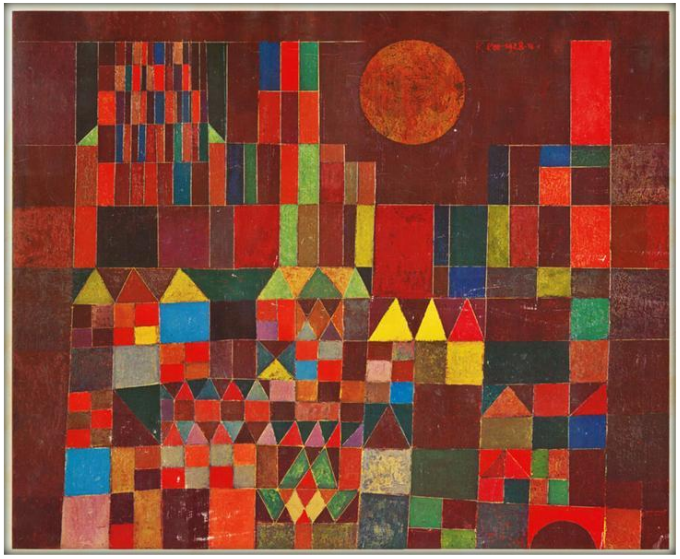

For example, German artist Paul Klee used geometric different colours and sizes of shapes to create his cityscapes, such as ‘Castle and Sun’.

twinkl.com

Frank Barnes School World Maths Day Timetable

Time	Wednesday 2nd April 2025
9am – 9.30am	**Assembly for World Maths Day** Discuss World Maths Day and go through the timetable for the day. 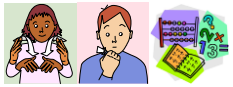
9.30am-10.30am	**Puzzle Hunt** In groups, we will have a puzzle hunt for art and find out what the paintings are. 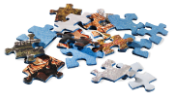
10:45am-11:00am	Play
11.00-12.00pm	**Paintings** We will create our artwork from the puzzle hunt. 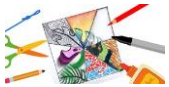
12.00pm-1.00pm	Lunch and play
1:00pm-2:00pm	**Maths and Artists** Each class will look at their chosen artist, discuss how Maths was used and create our own artwork. 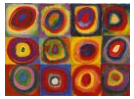
2:00pm-2.15pm	Play
2.15pm-3.00pm	**Number Line Game** We will work out math sums and use a physical number line to show our numbers! 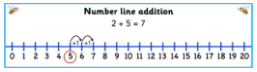
3.00pm-3:25pm	**Assembly** Share how we felt about today's Maths Day, discuss what we learnt and what we liked. 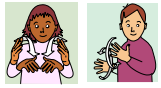

twinkl.com

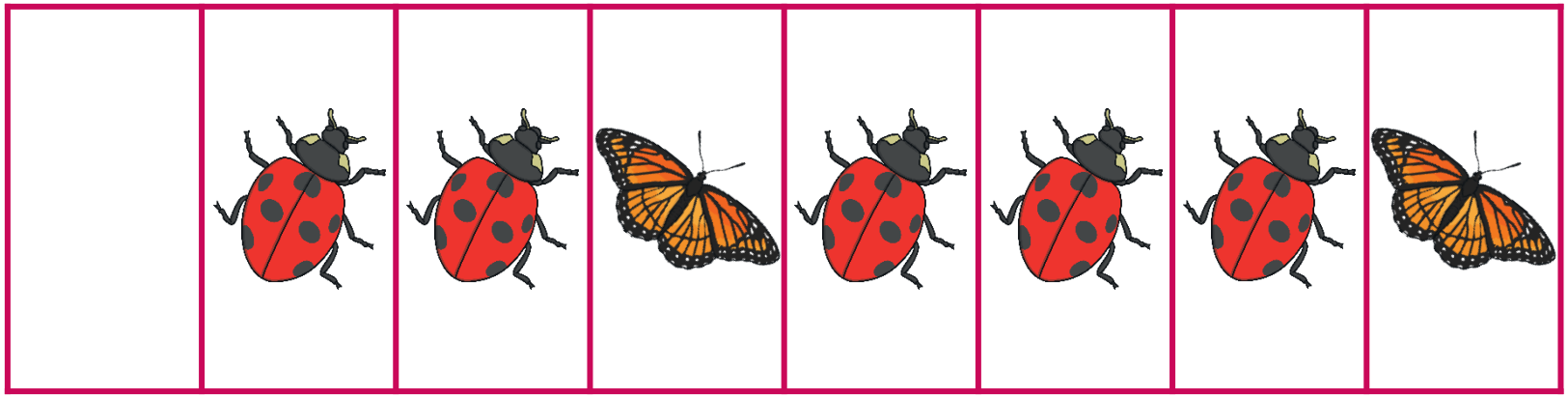

What minibeast is missing?

twinkl.com

half of 16

A 8

B 7

C 6

twinkl.com

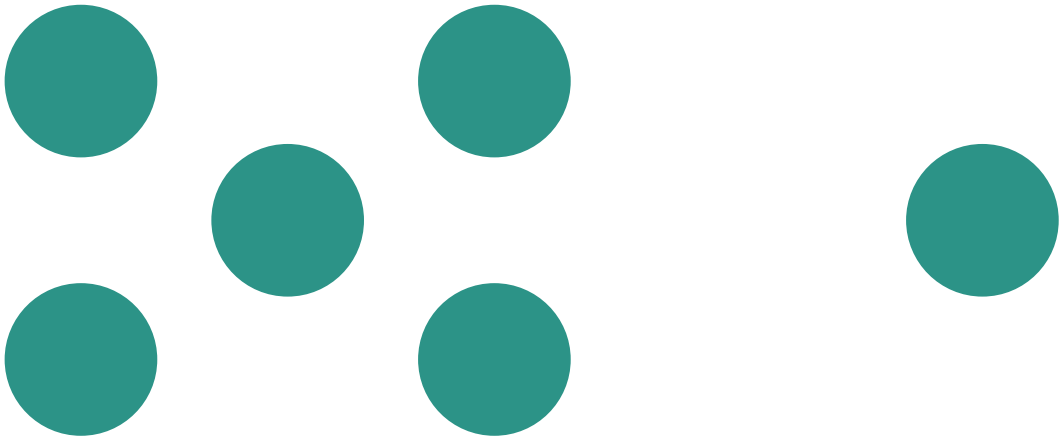

twinkl.com

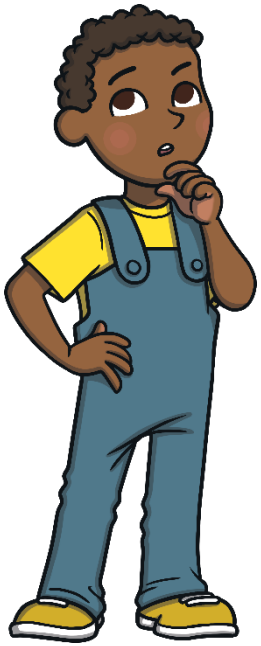

What does this symbol mean?

>

twinkl.com

What shape is missing?

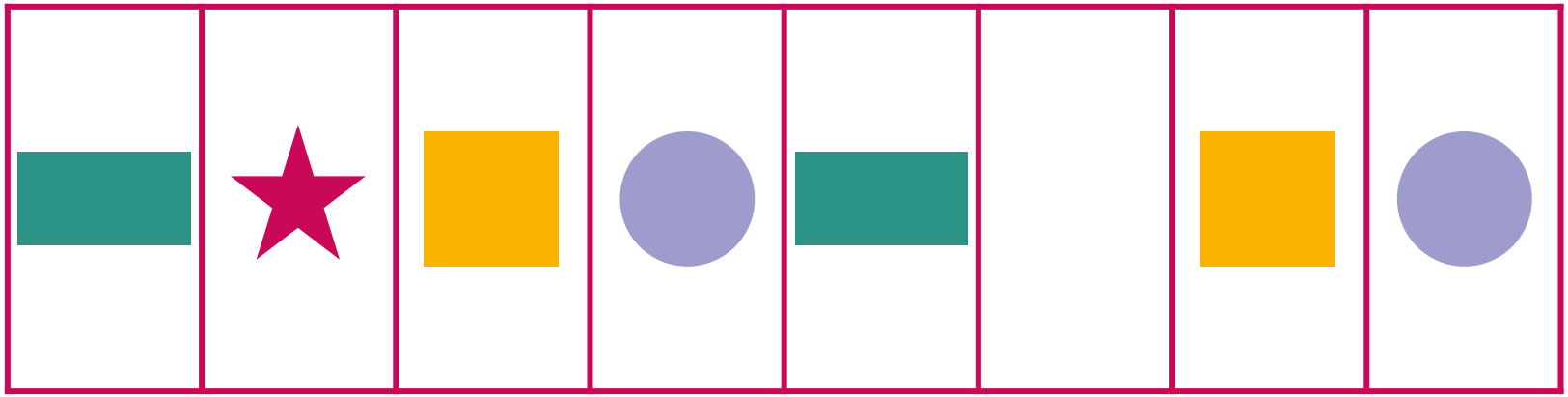

twinkl.com

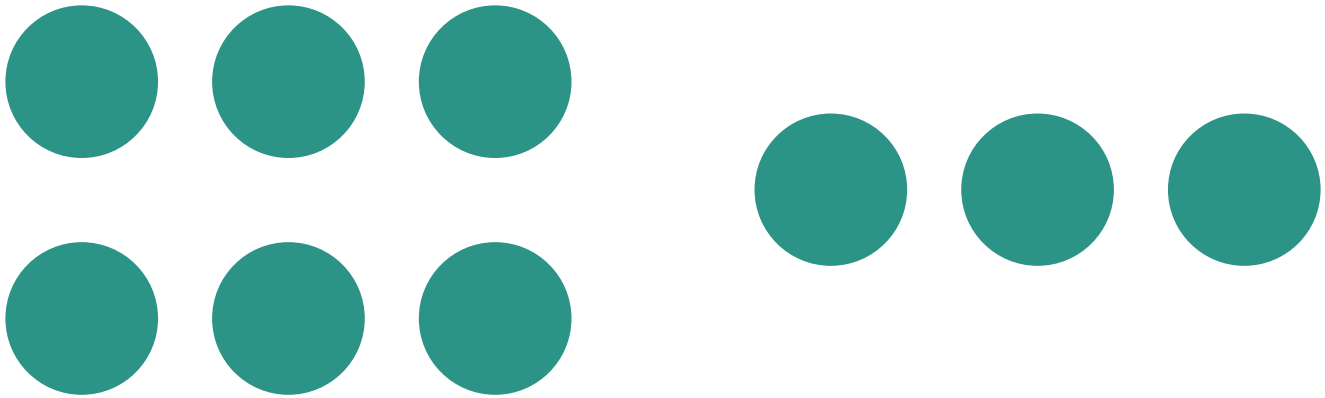

twinkl.com

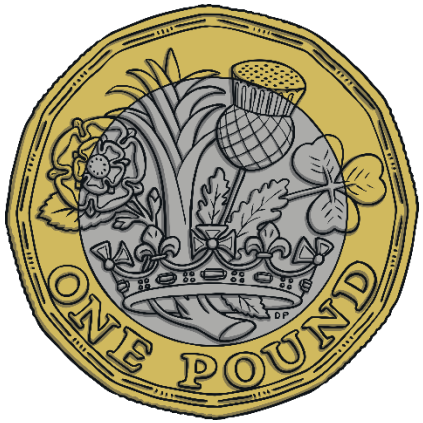

There is £1 made up of 10p coins.
How many coins are there?

twinkl.com

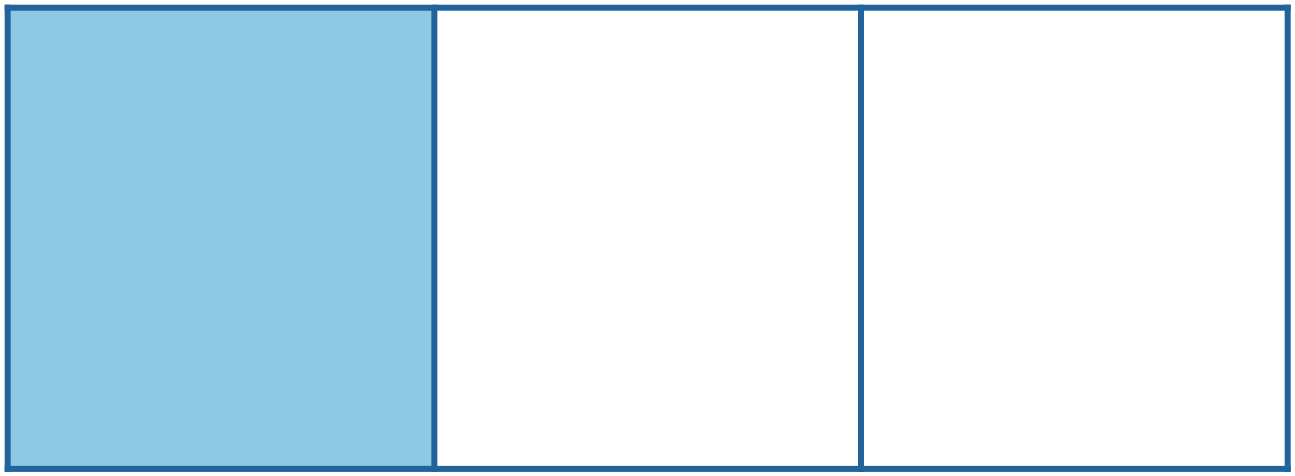

What fraction of this shape is blue?

twinkl.com

4 Groups

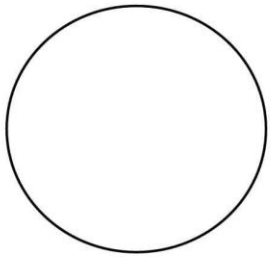

circle

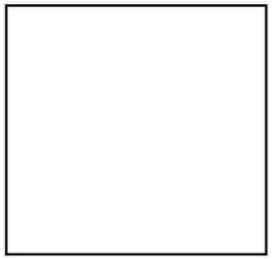

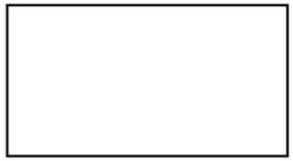

square

rectangle

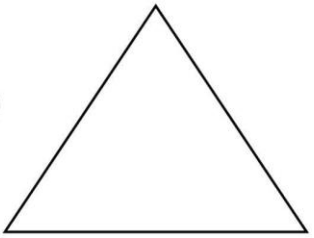

triangle

twinkl.com

Circle Group

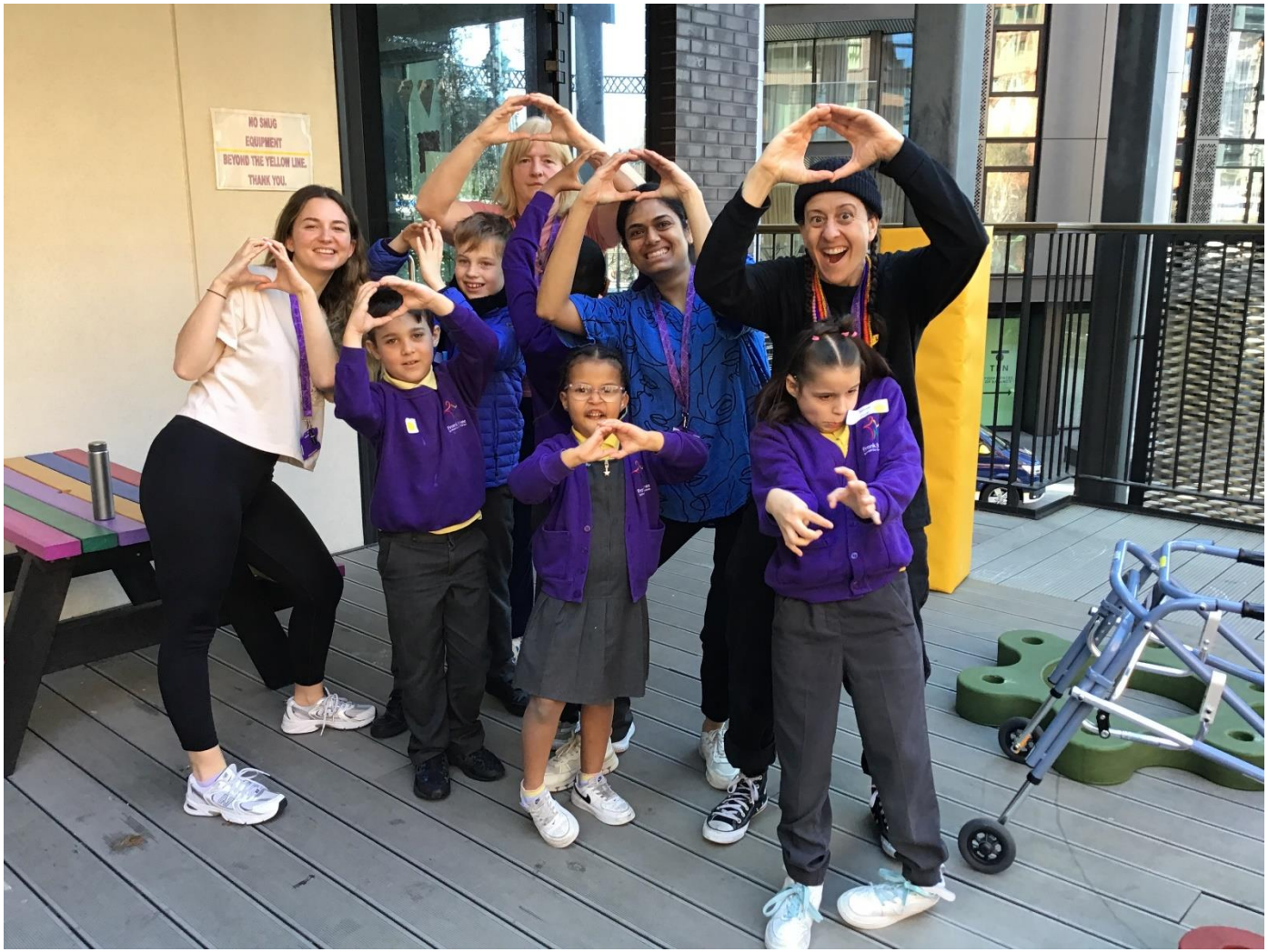

twinkl.com

Triangle Group

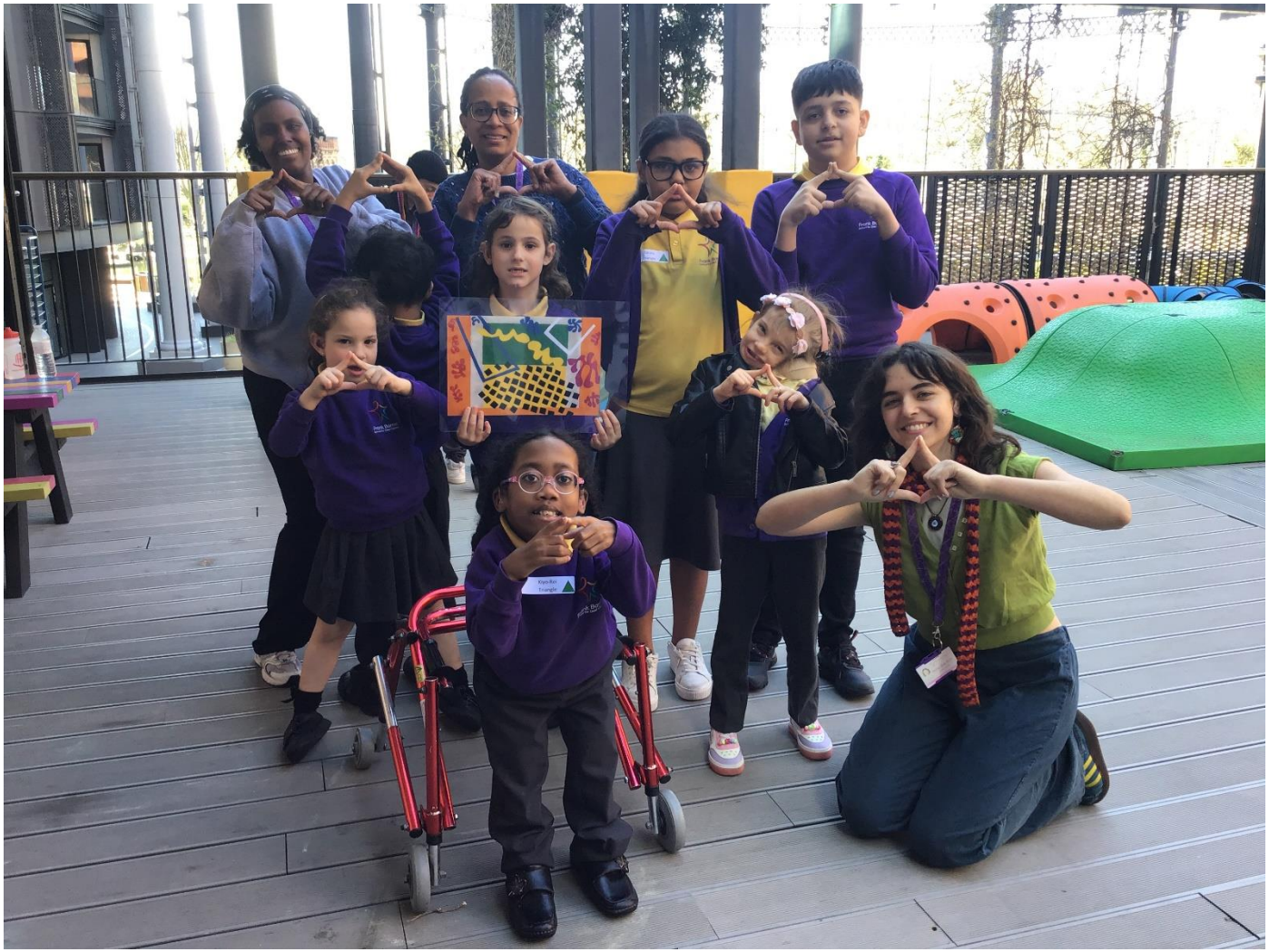

twinkl.com

Square Group

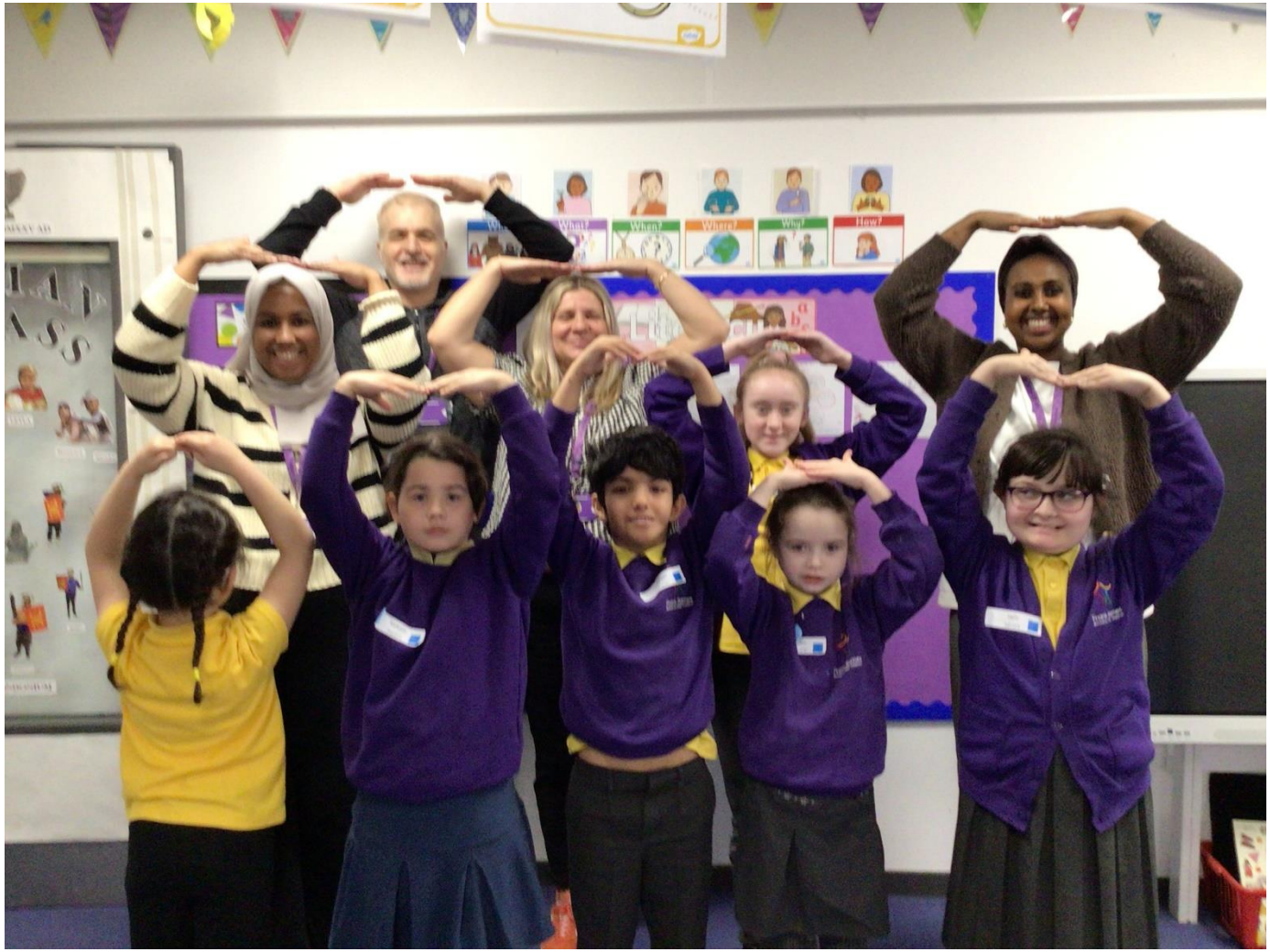

twinkl.com

Rectangle Group

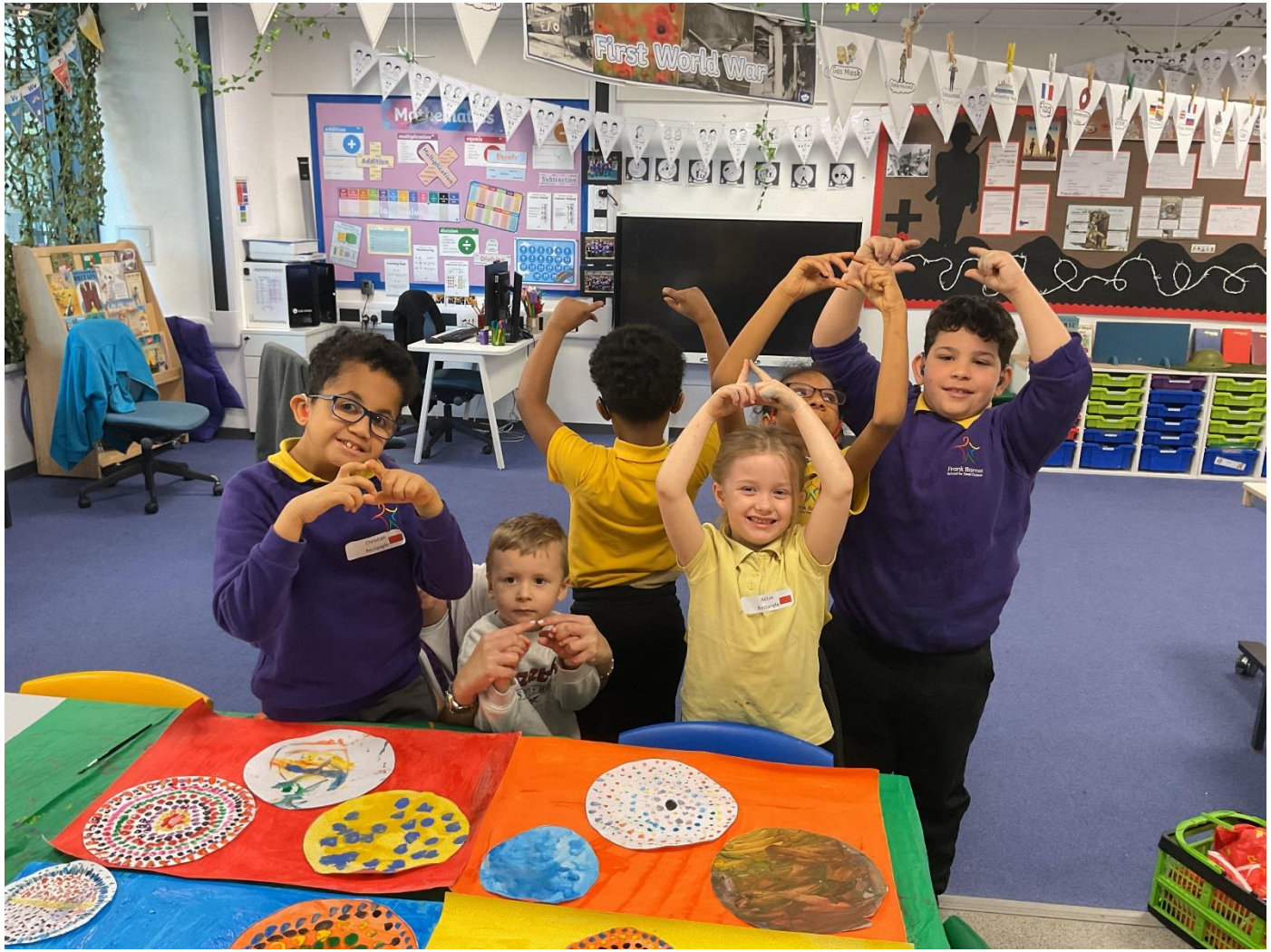

twinkl.com

Puzzle Hunt

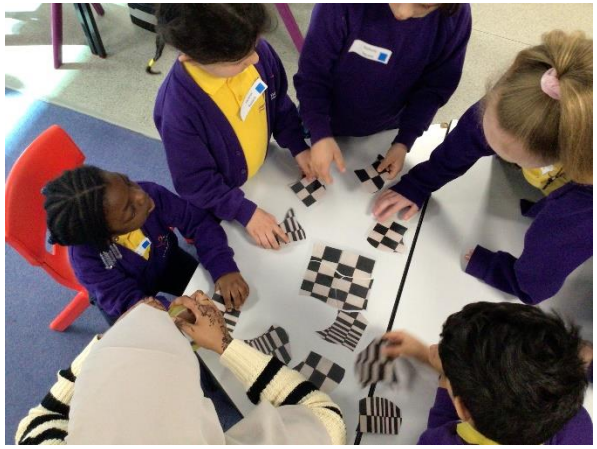

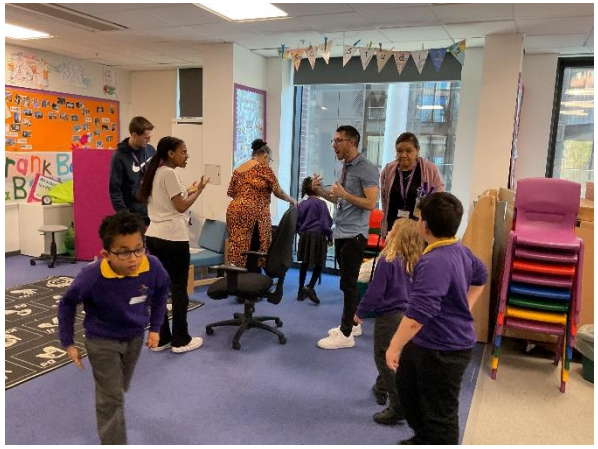

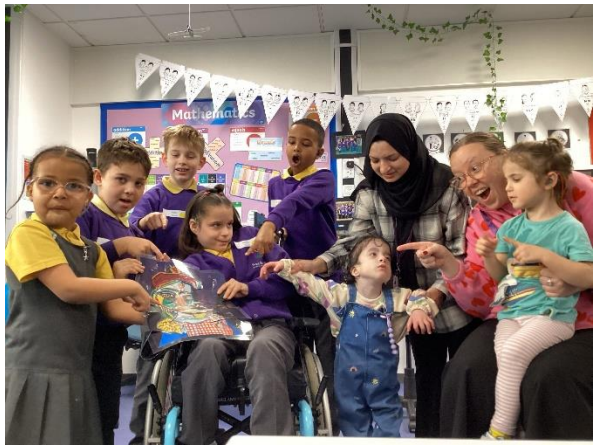

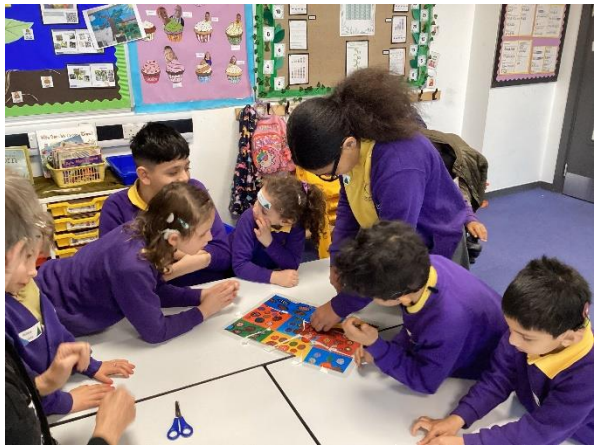

twinkl.com

Paintings

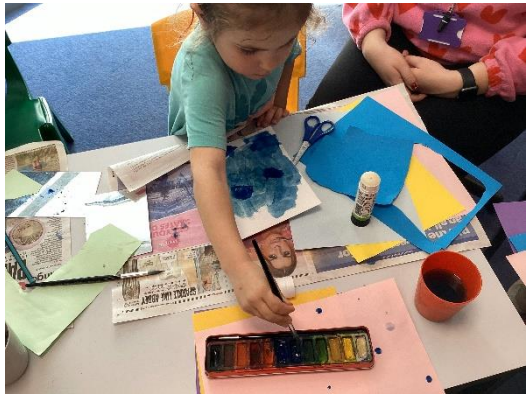

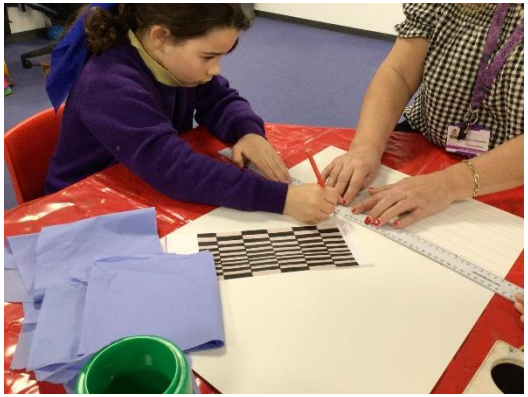

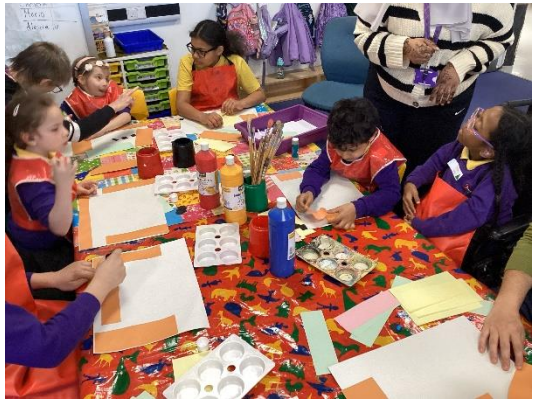

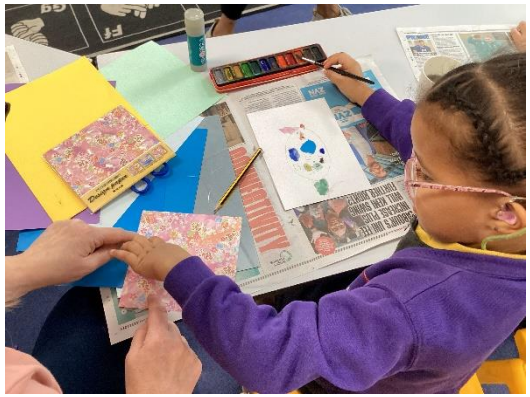

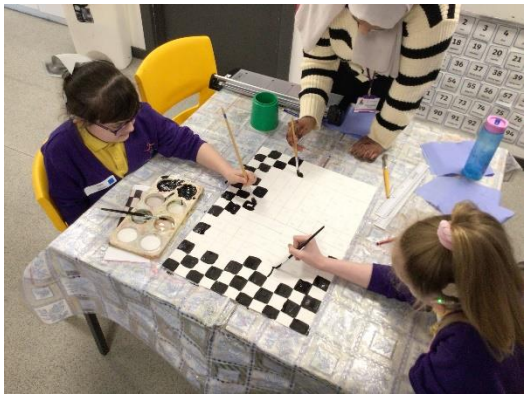

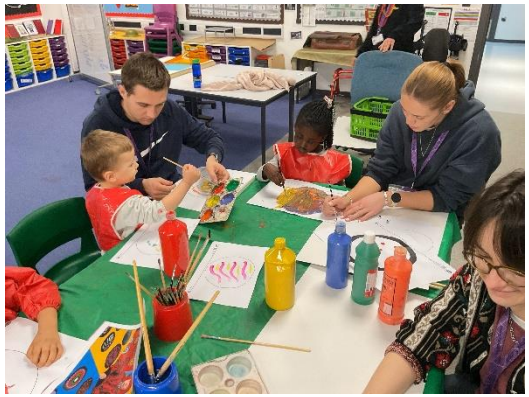

twinkl.com

Round-Up Chat

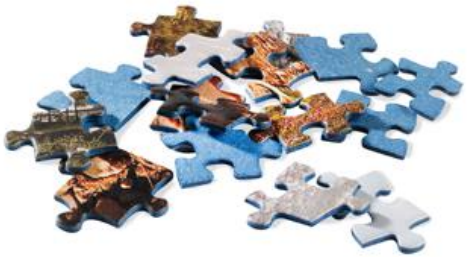

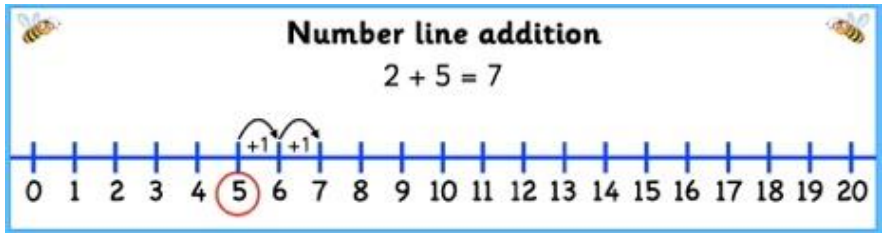

What have you enjoyed today?

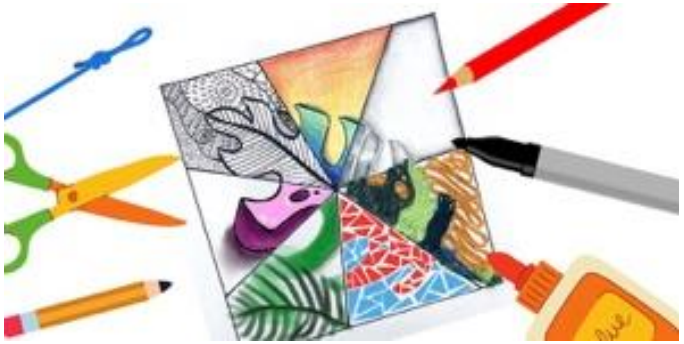

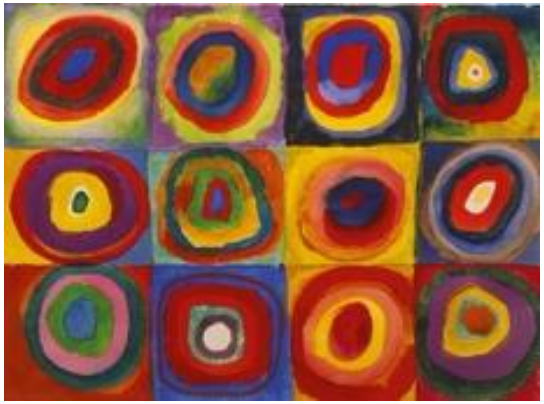

twinkl.com

Pupil Feedback

Year 3 – “I enjoyed the puzzle hunt”.

Year 1 – “I liked painting today”.

Year 2 - “I enjoyed the number line game”.

Year 5 – “I liked the searching for puzzles activity”.

twinkl.com

Round-Up Chat

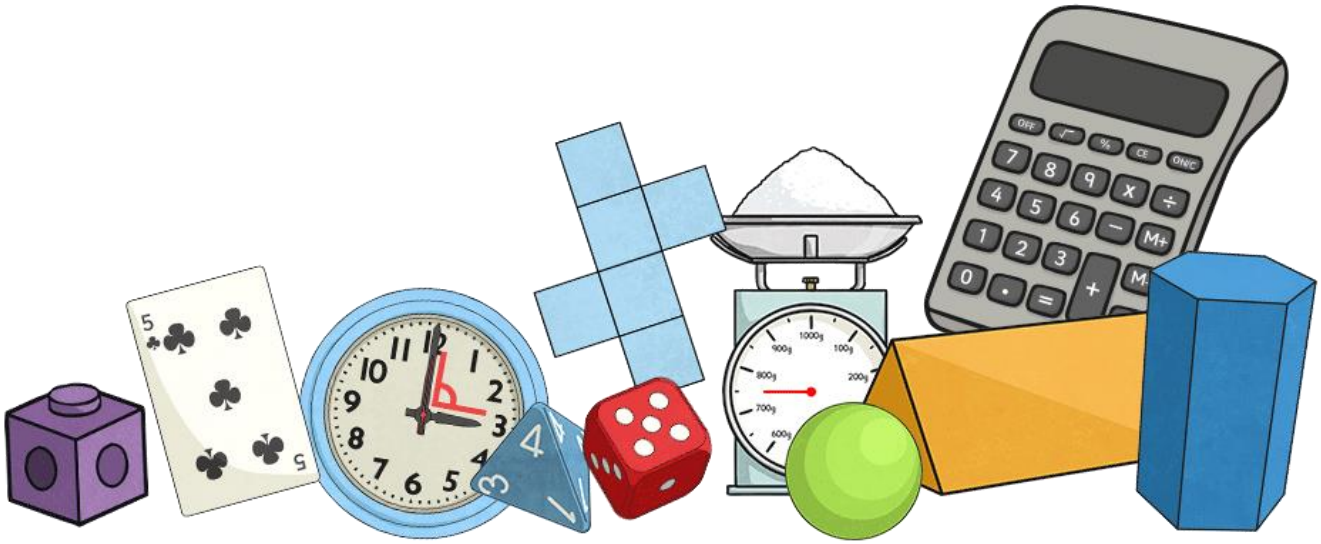

What have you discovered about yourself today?

twinkl.com

Pupil Feedback

Year 2 – “I discovered that I am very good at painting”.

Year 5 – “I learnt that I like Bridget Riley, the artist”.

Year 4 – “I discovered that I really like Pablo Picasso. I enjoyed the art activity today because it was very quiet, calm and there were no distractions or interruptions. I was completely focussed”.

Year 5 – “I feel that my art skills have really improved”.

twinkl.com

One sign/one word about our Maths Day today.

Inspired

Calm

Happy

Exciting

Colourful

Creative

Communicate

Eye-opening

Nice

twinkl.com

One sign/one word about our Maths Day today.

Delight

Immersed

Help

Teamwork

Glad

Enjoy

Ideas

Everything

Therapy

twinkl.com